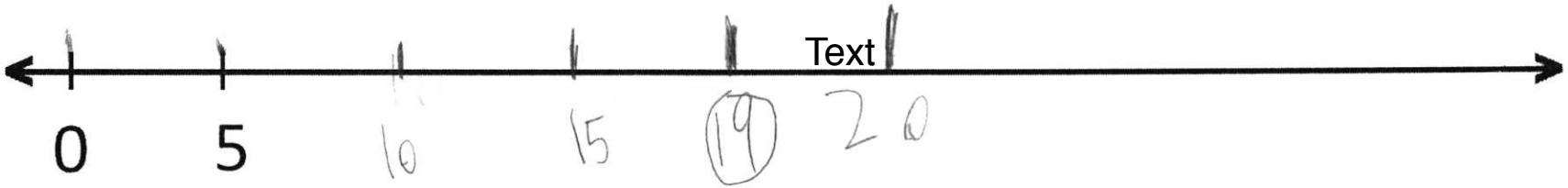

A

Where does 19 go on the number line? Show or explain how you know.

it doesit go on the number line, because it is. counting by fives.

©2016 OGAPMath LLC. For noncommercial use only. This product is the result of a collaborative effort between the Ongoing Assessment Project (OGAP) and the Consortium for Policy Research in Education (CPRE) which was funded by the National Science Foundation (DRL-16208888).

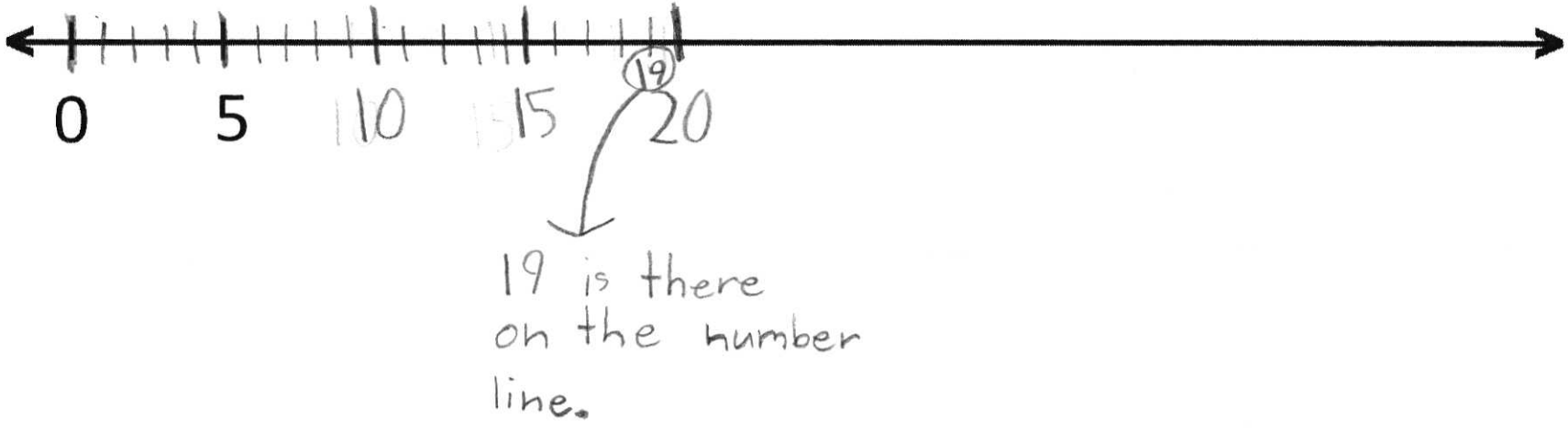

B

Where does 19 go on the number line? Show or explain how you know.

©2016 OGAPMath LLC. For noncommercial use only. This product is the result of a collaborative effort between the Ongoing Assessment Project (OGAP) and the Consortium for Policy Research in Education (CPRE) which was funded by the National Science Foundation (DRL-16208888).

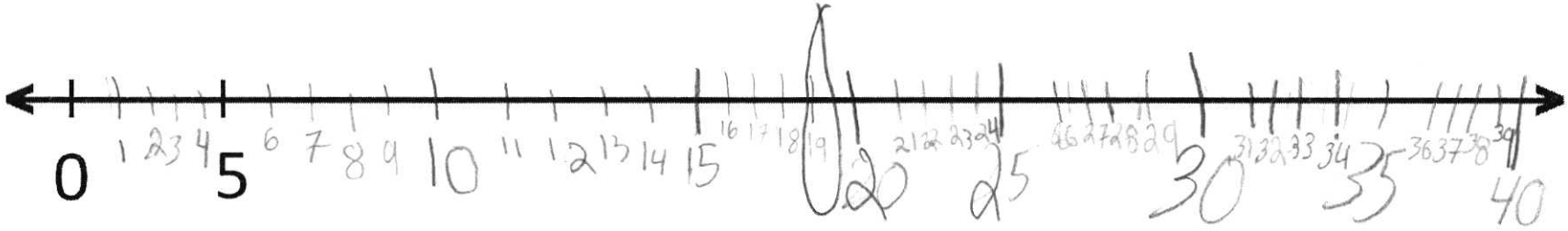

C

Where does 19 go on the number line? Show or explain how you know.

©2016 OGAPMath LLC. For noncommercial use only. This product is the result of a collaborative effort between the Ongoing Assessment Project (OGAP) and the Consortium for Policy Research in Education (CPRE) which was funded by the National Science Foundation (DRL-16208888).

Where does 19 go on the number line? Show or explain how you know.

D

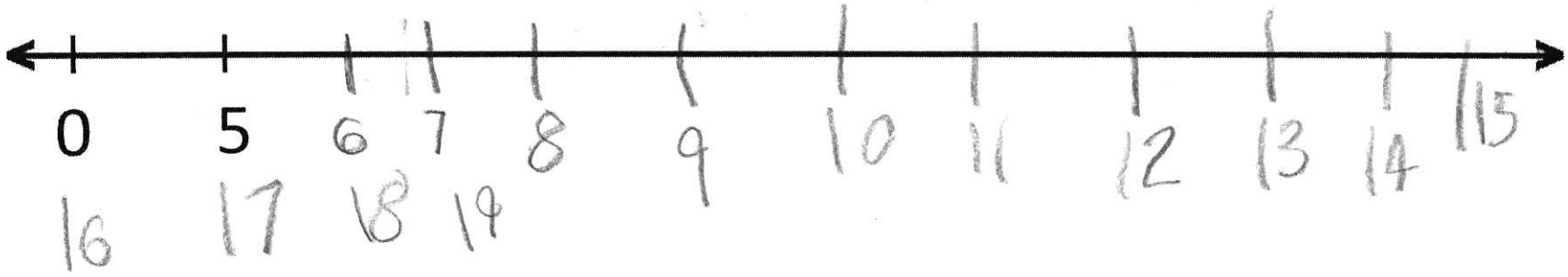

©2016 OGAPMath LLC. For noncommercial use only. This product is the result of a collaborative effort between the Ongoing Assessment Project (OGAP) and the Consortium for Policy Research in Education (CPRE) which was funded by the National Science Foundation (DRL-16208888).

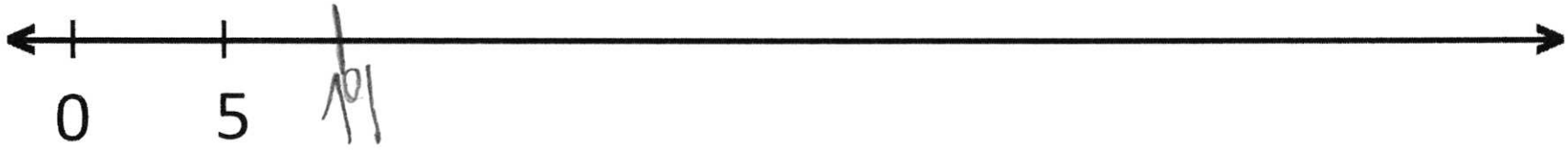

E

Where does 19 go on the number line? Show or explain how you know.

©2016 OGAPMath LLC. For noncommercial use only. This product is the result of a collaborative effort between the Ongoing Assessment Project (OGAP) and the Consortium for Policy Research in Education (CPRE) which was funded by the National Science Foundation (DRL-16208888).

Where does 19 go on the number line? Show or explain how you know.

F

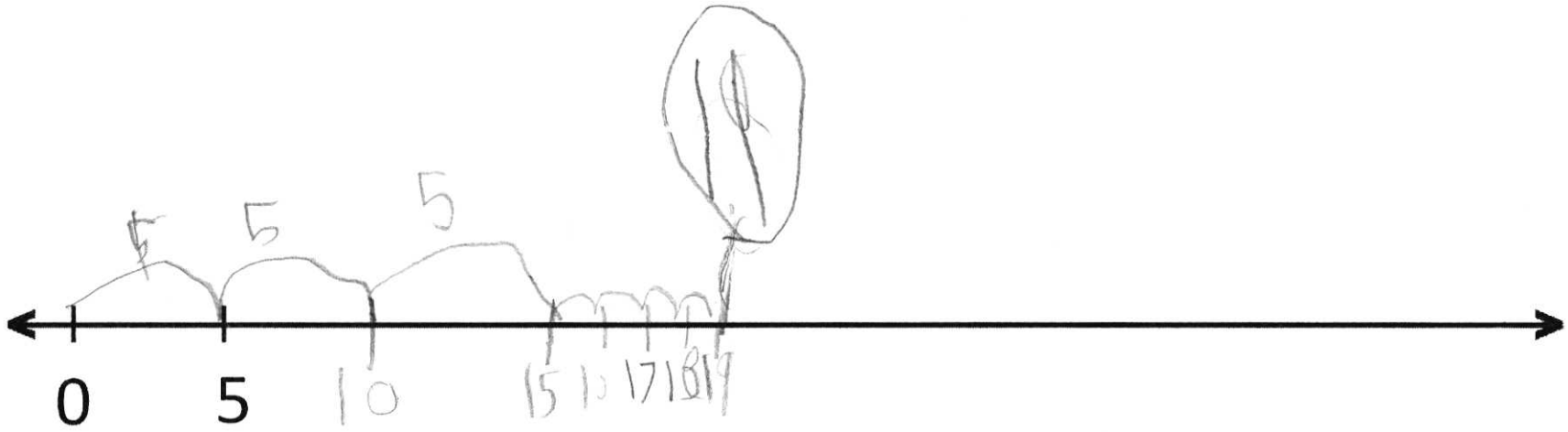

©2016 OGAPMath LLC. For noncommercial use only. This product is the result of a collaborative effort between the Ongoing Assessment Project (OGAP) and the Consortium for Policy Research in Education (CPRE) which was funded by the National Science Foundation (DRL-16208888).

Where does 19 go on the number line? Show or explain how you know.

G

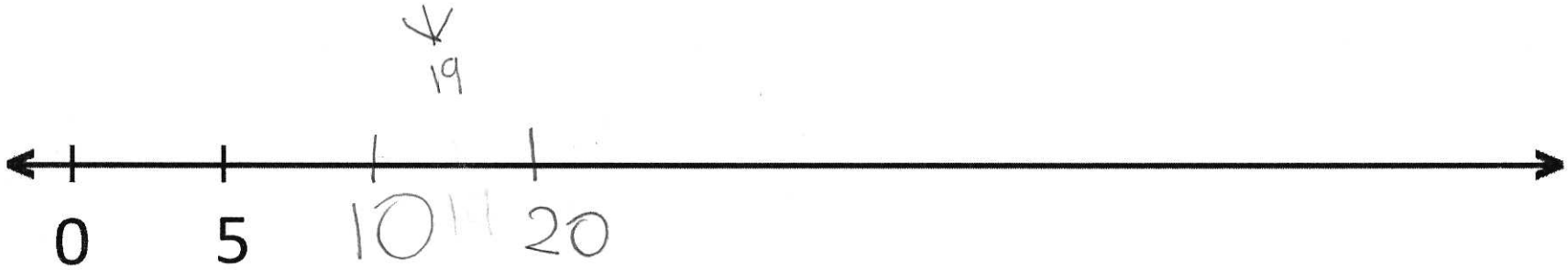

19 is before 20

©2016 OGAPMath LLC. For noncommercial use only. This product is the result of a collaborative effort between the Ongoing Assessment Project (OGAP) and the Consortium for Policy Research in Education (CPRE) which was funded by the National Science Foundation (DRL-16208888).

Where does 19 go on the number line? Show or explain how you know.

H

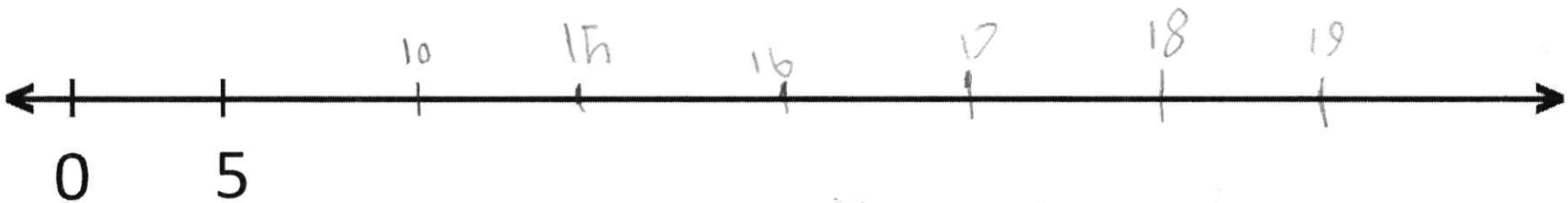

©2016 OGAPMath LLC. For noncommercial use only. This product is the result of a collaborative effort between the Ongoing Assessment Project (OGAP) and the Consortium for Policy Research in Education (CPRE) which was funded by the National Science Foundation (DRL-16208888).

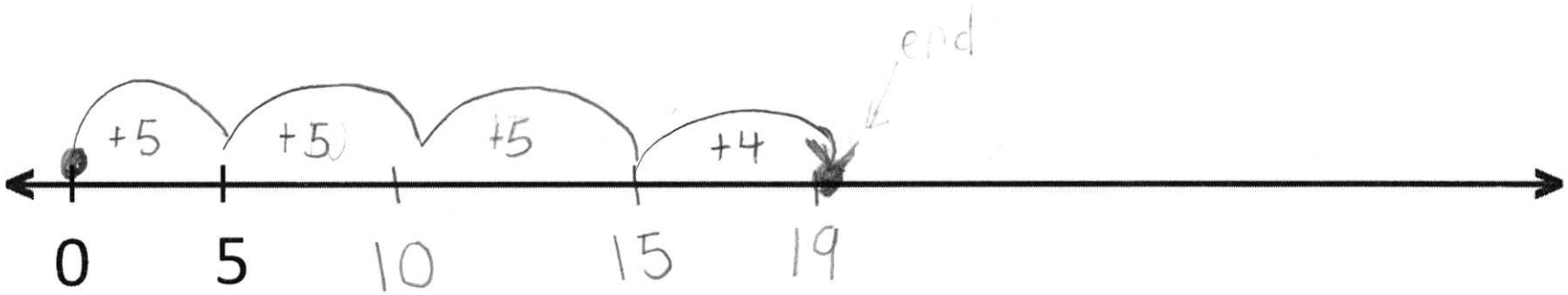

Where does 19 go on the number line? Show or explain how you know.

©2016 OGAPMath LLC. For noncommercial use only. This product is the result of a collaborative effort between the Ongoing Assessment Project (OGAP) and the Consortium for Policy Research in Education (CPRE) which was funded by the National Science Foundation (DRL-16208888).

Where does 19 go on the number line? Show or explain how you know.

J

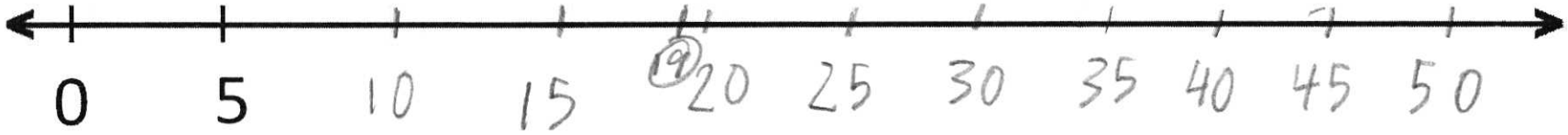

©2016 OGAPMath LLC. For noncommercial use only. This product is the result of a collaborative effort between the Ongoing Assessment Project (OGAP) and the Consortium for Policy Research in Education (CPRE) which was funded by the National Science Foundation (DRL-16208888).

Where does 19 go on the number line? Show or explain how you know.

K

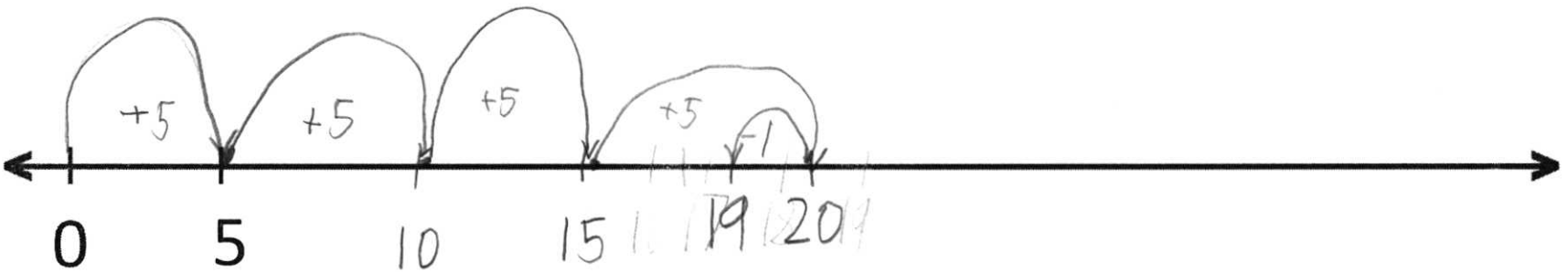

19 is before 20 so you go from 0 to 5, then 5 to 10, ten to 15, 15 to 20, 20 to 19.

©2016 OGAPMath LLC. For noncommercial use only. This product is the result of a collaborative effort between the Ongoing Assessment Project (OGAP) and the Consortium for Policy Research in Education (CPRE) which was funded by the National Science Foundation (DRL-16208888).

Where does 19 go on the number line? Show or explain how you know.

L

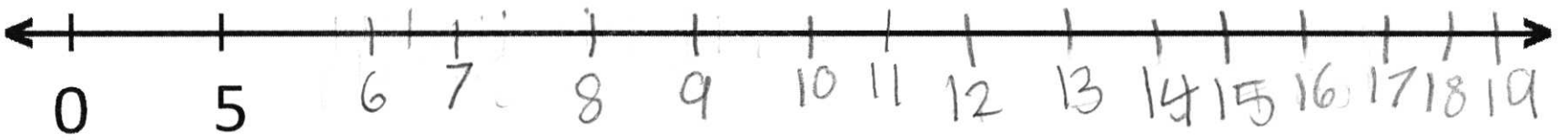

©2016 OGAPMath LLC. For noncommercial use only. This product is the result of a collaborative effort between the Ongoing Assessment Project (OGAP) and the Consortium for Policy Research in Education (CPRE) which was funded by the National Science Foundation (DRL-16208888).

Where does 19 go on the number line? Show or explain how you know.

M

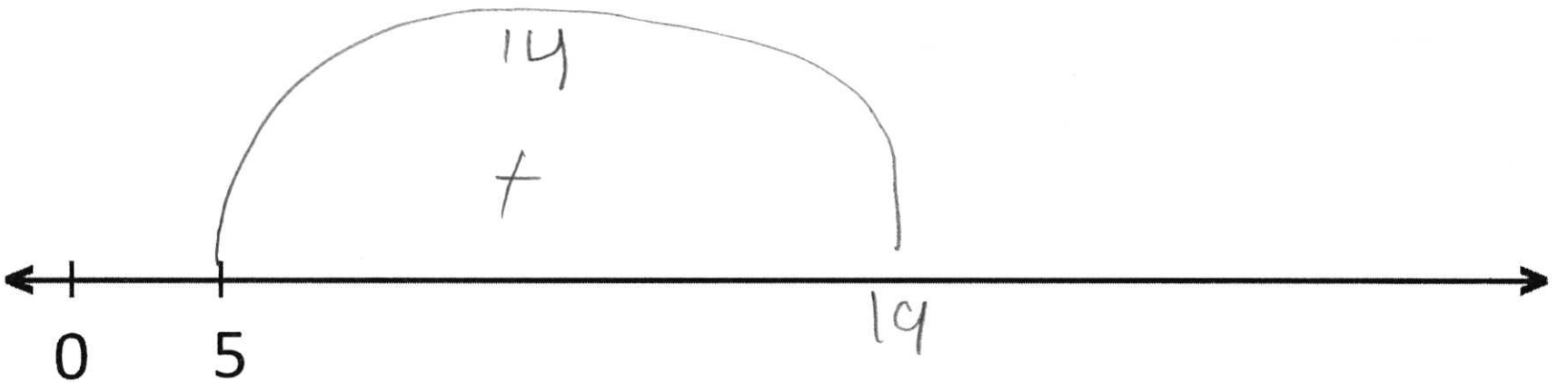

5 + 14 = 19

©2016 OGAPMath LLC. For noncommercial use only. This product is the result of a collaborative effort between the Ongoing Assessment Project (OGAP) and the Consortium for Policy Research in Education (CPRE) which was funded by the National Science Foundation (DRL-16208888).