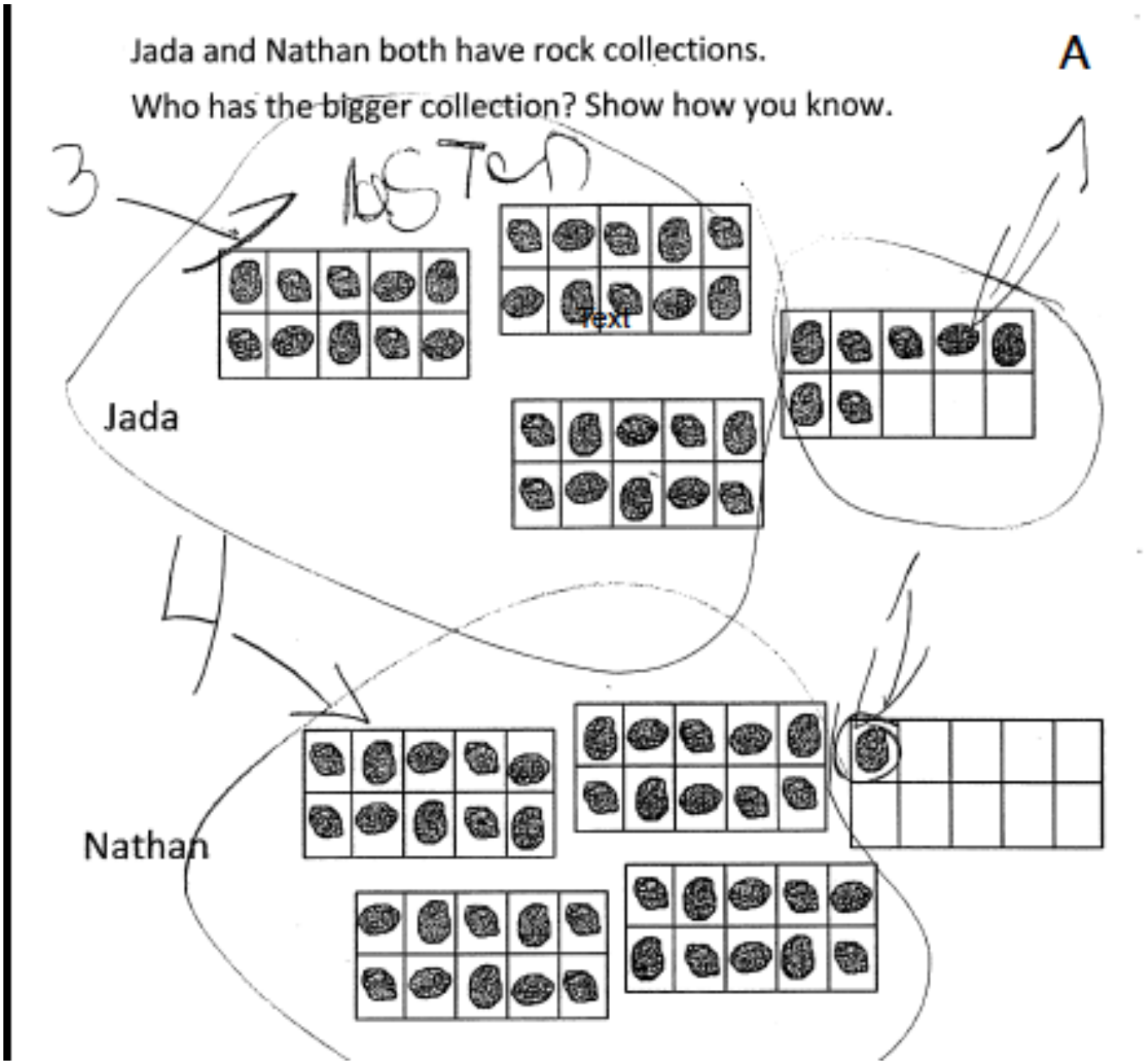

@2016 OGAPMath LLC. For noncommercial use only. This product is the result of a collaborative effort between the Ongoing Assessment Project (OGAP) and the Consortium for Policy Research in Education (CPRE) which was funded by the National Science Foundation (DRL-16208888).

Jada and Nathan both have rock collections.

Who has the bigger collection? Show how you know.

B

Jada

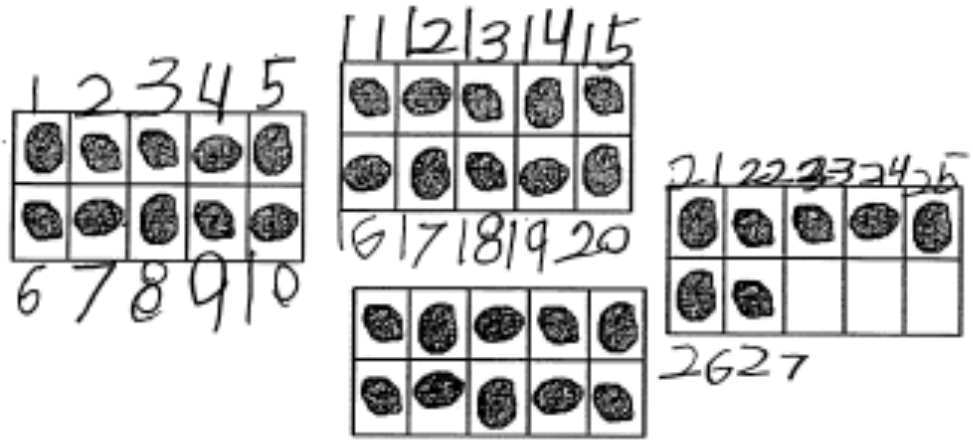

Nathan

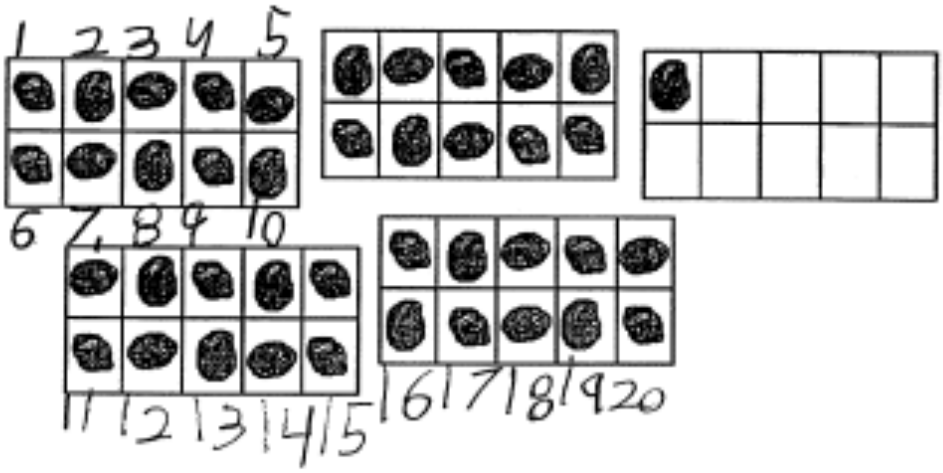

@2016 OGAPMath LLC. For noncommercial use only. This product is the result of a collaborative effort between the Ongoing Assessment Project (OGAP) and the Consortium for Policy Research in Education (CPRE) which was funded by the National Science Foundation (DRL-16208888).

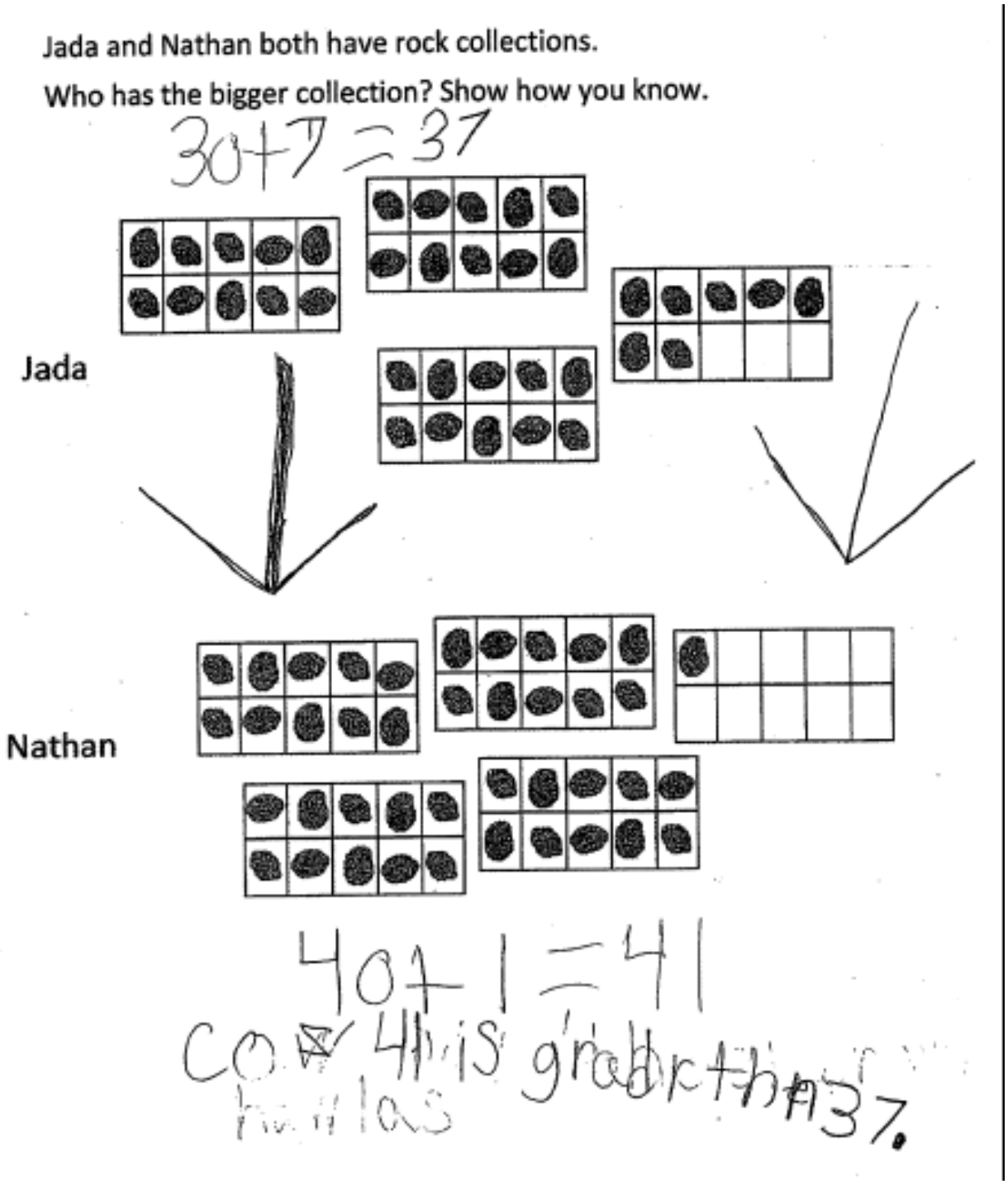

@2016 OGAPMath LLC. For noncommercial use only. This product is the result of a collaborative effort between the Ongoing Assessment Project (OGAP) and the Consortium for Policy Research in Education (CPRE) which was funded by the National Science Foundation (DRL-16208888).

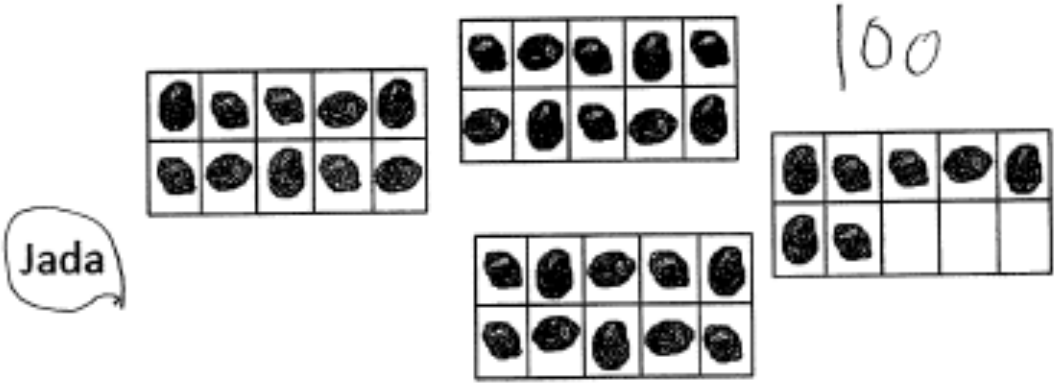

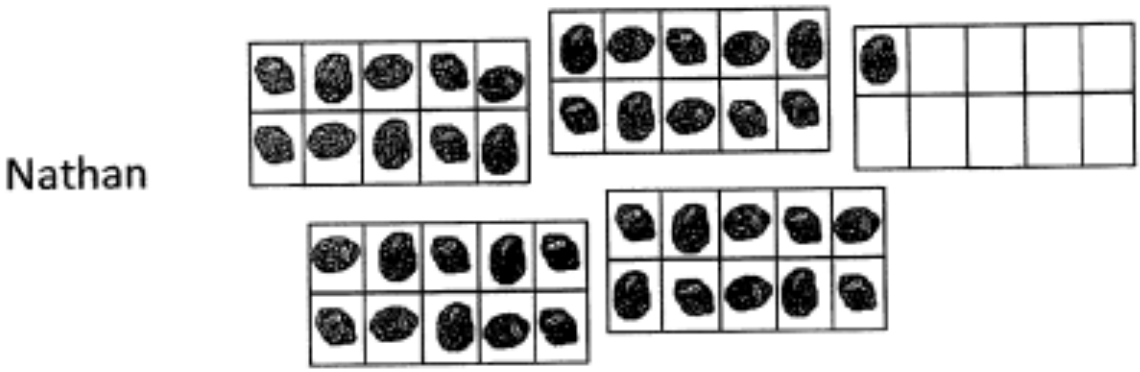

D

Jada and Nathan both have rock collections.

Who has the bigger collection? Show how you know.

@2016 OGAPMath LLC. For noncommercial use only. This product is the result of a collaborative effort between the Ongoing Assessment Project (OGAP) and the Consortium for Policy Research in Education (CPRE) which was funded by the National Science Foundation (DRL-16208888).

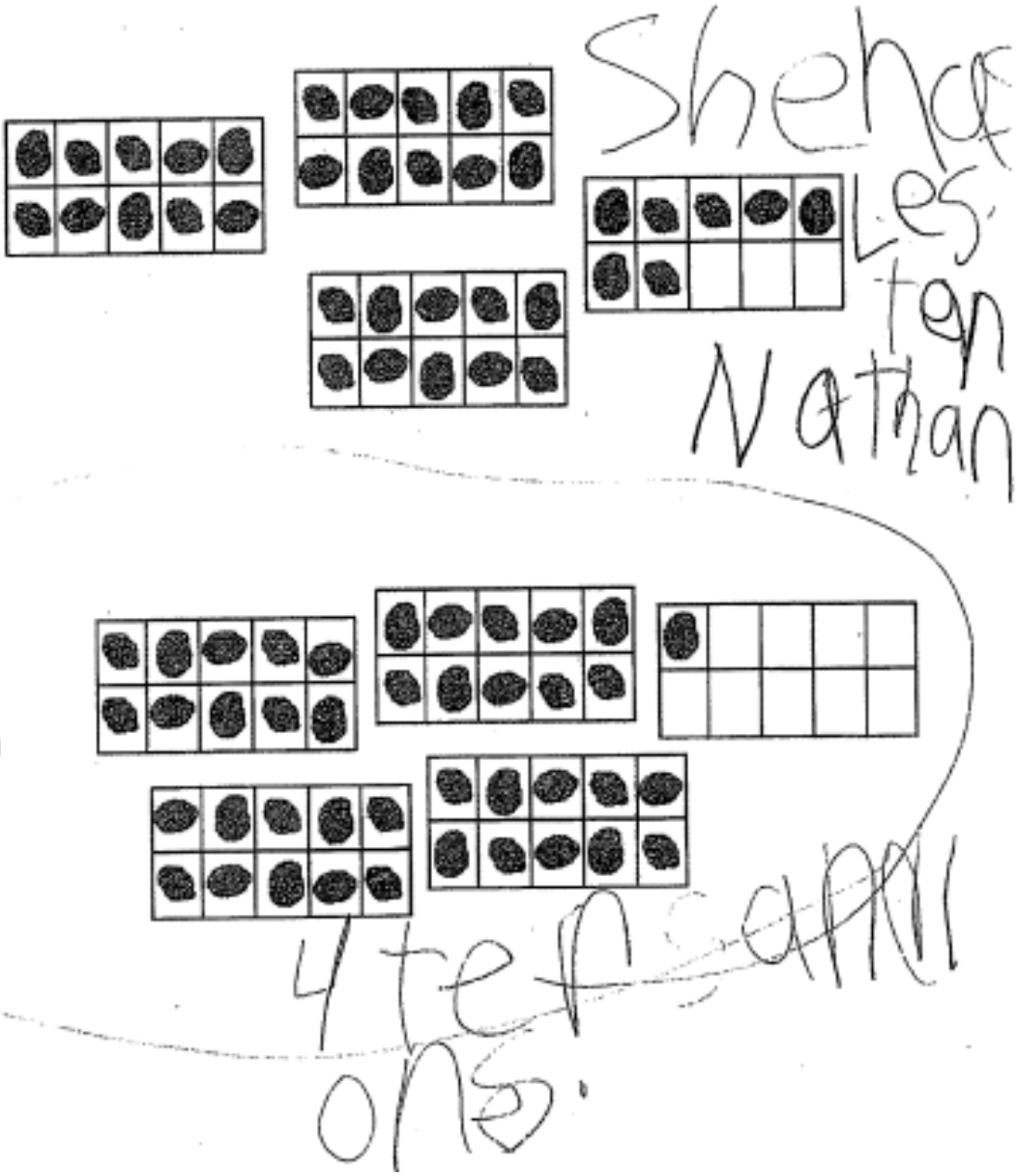

E

Name _____ Date _____

Jada and Nathan both have rock collections.

Who has the bigger collection? Show how you know.

@2016 OGAPMath LLC. For noncommercial use only. This product is the result of a collaborative effort between the Ongoing Assessment Project (OGAP) and the Consortium for Policy Research in Education (CPRE) which was funded by the National Science Foundation (DRL-16208888).

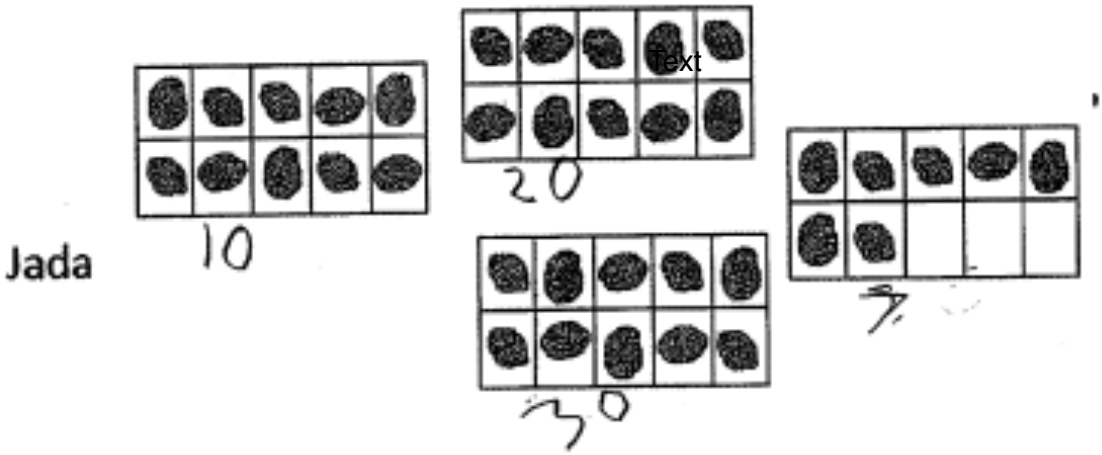

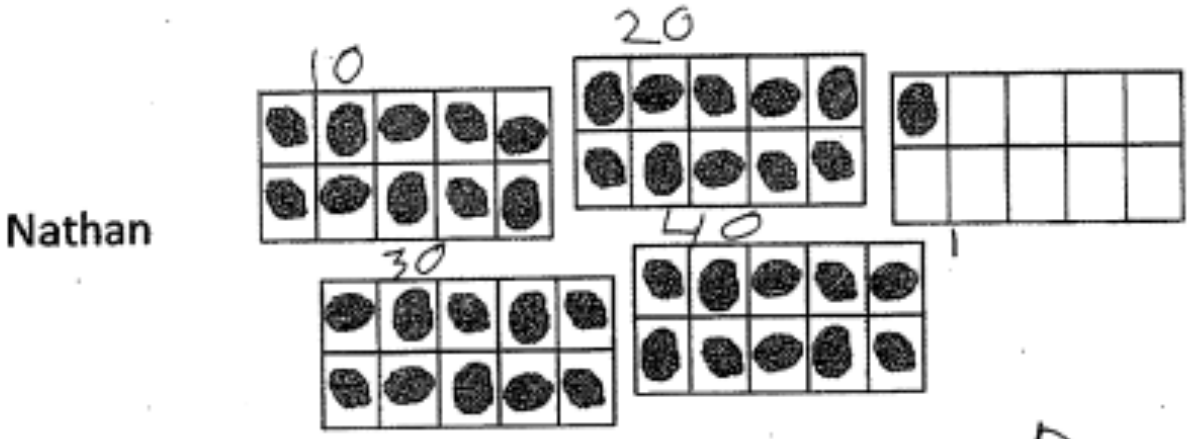

F

Jada and Nathan both have rock collections.

Who has the bigger collection? Show how you know.

Nathan has mor

Nathan oldr than Jada

@2016 OGAPMath LLC. For noncommercial use only. This product is the result of a collaborative effort between the Ongoing Assessment Project (OGAP) and the Consortium for Policy Research in Education (CPRE) which was funded by the National Science Foundation (DRL-16208888).

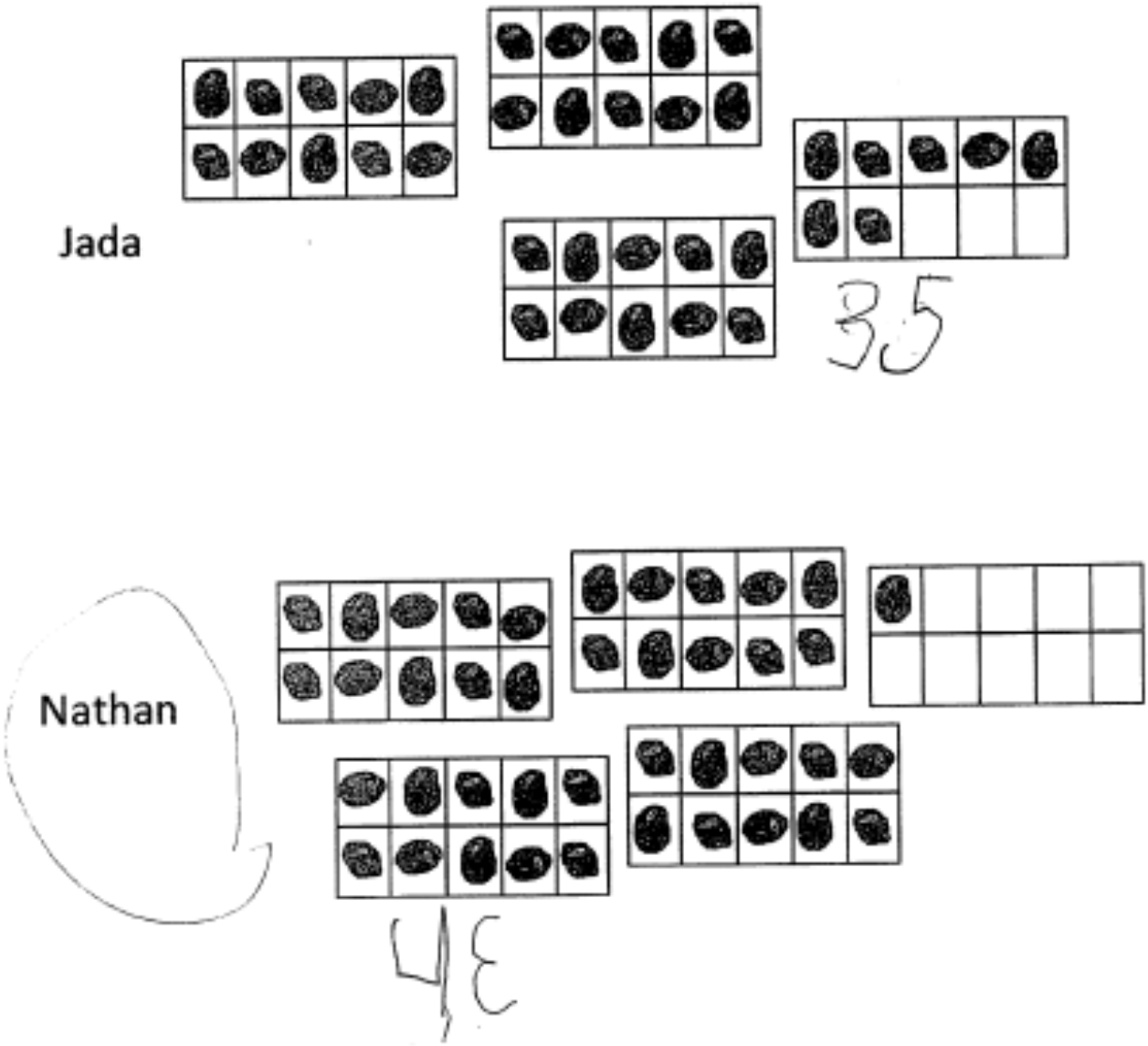

Jada and Nathan both have rock collections. **G**

Who has the bigger collection? Show how you know.

@2016 OGAPMath LLC. For noncommercial use only. This product is the result of a collaborative effort between the Ongoing Assessment Project (OGAP) and the Consortium for Policy Research in Education (CPRE) which was funded by the National Science Foundation (DRL-16208888).

H

Jada and Nathan both have rock collections.

Who has the bigger collection? Show how you know.

10+10+10+7=37

Jada

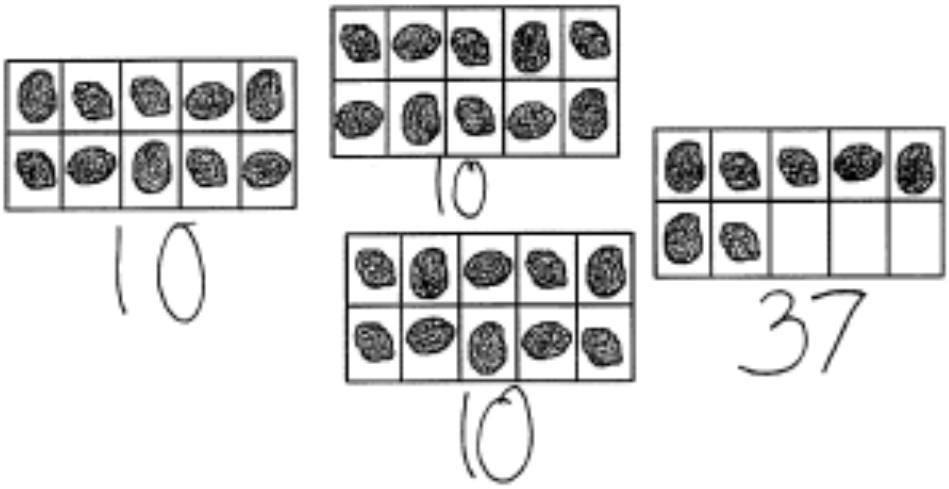

Nathan

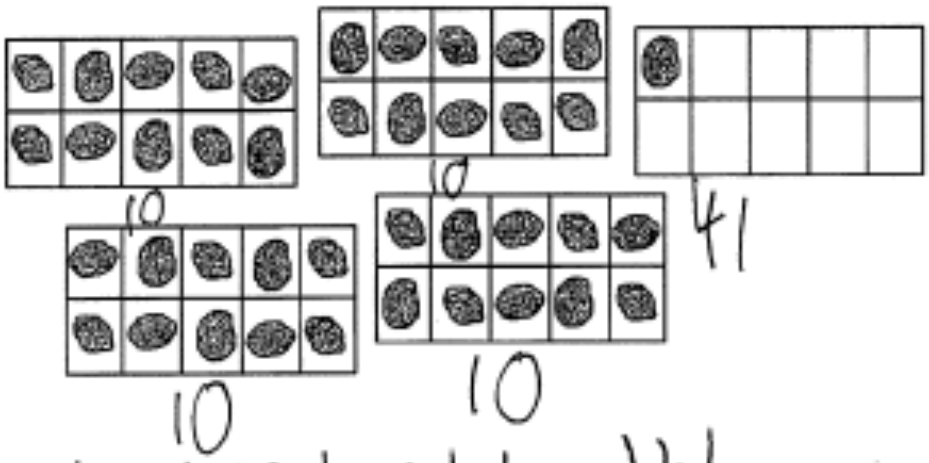

10+10+10+10+1=41

©2016 OGAPMath LLC. For noncommercial use only. This product is the result of a collaborative effort between the Ongoing Assessment Project (OGAP) and the Consortium for Policy Research in Education (CPRE) which was funded by the National Science Foundation (DRL-16208888).

Jada and Nathan both have rock collections.

Who has the bigger collection? Show how you know.

Jada

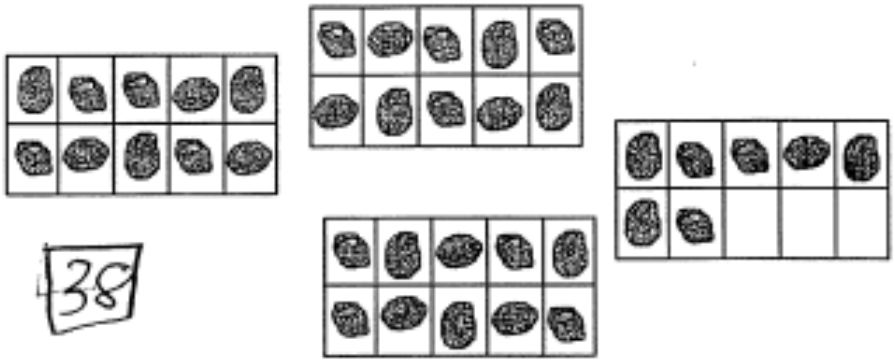

38

Nathan

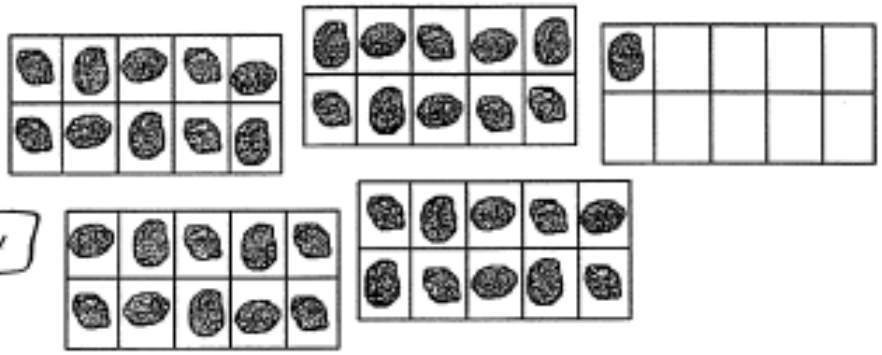

41

Nathan

Nathan has 4 ten frams full + 1 Jada has 3 ten frams full + 8.

54

@2016 OGAPMath LLC. For noncommercial use only. This product is the result of a collaborative effort between the Ongoing Assessment Project (OGAP) and the Consortium for Policy Research in Education (CPRE) which was funded by the National Science Foundation (DRL-16208888).

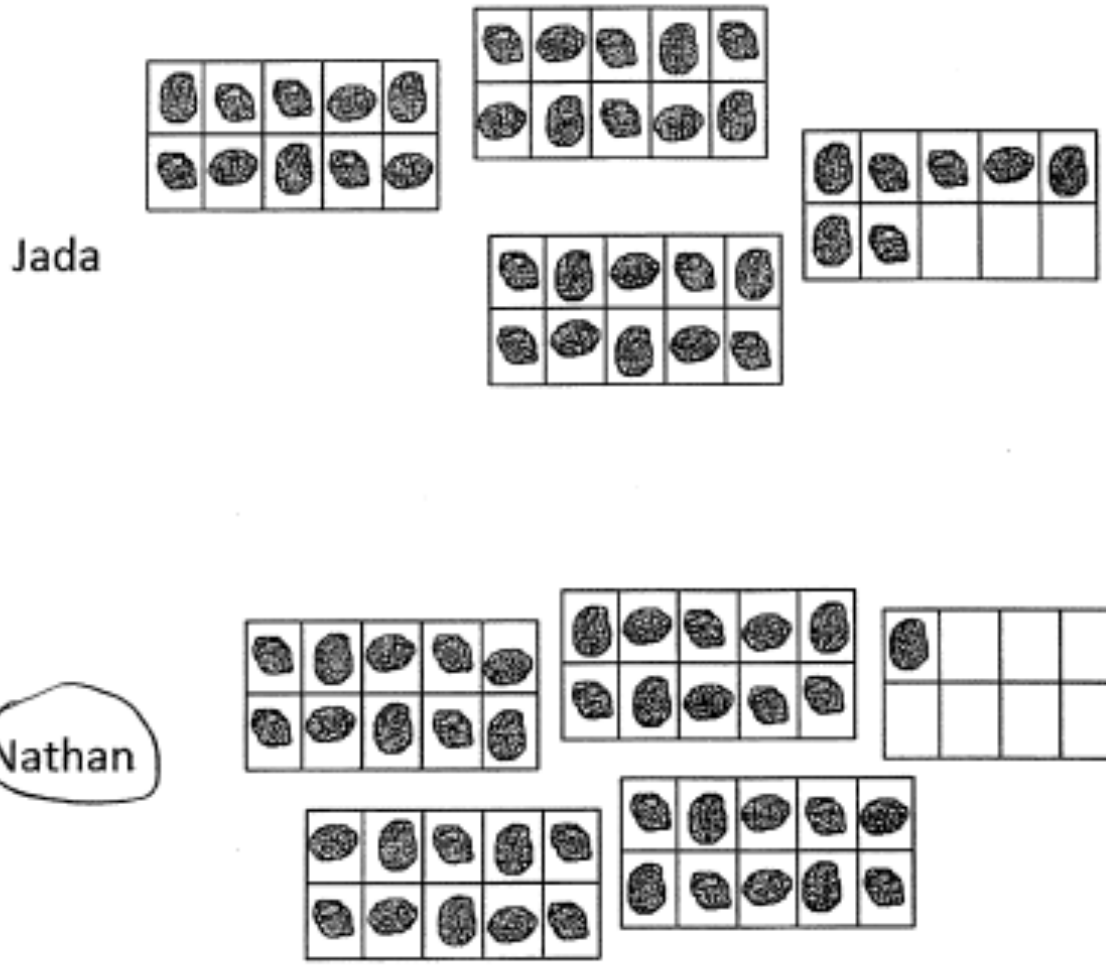

Jada and Nathan both have rock collections.

Who has the bigger collection? Show how you know.

J

@2016 OGAPMath LLC. For noncommercial use only. This product is the result of a collaborative effort between the Ongoing Assessment Project (OGAP) and the Consortium for Policy Research in Education (CPRE) which was funded by the National Science Foundation (DRL-16208888).

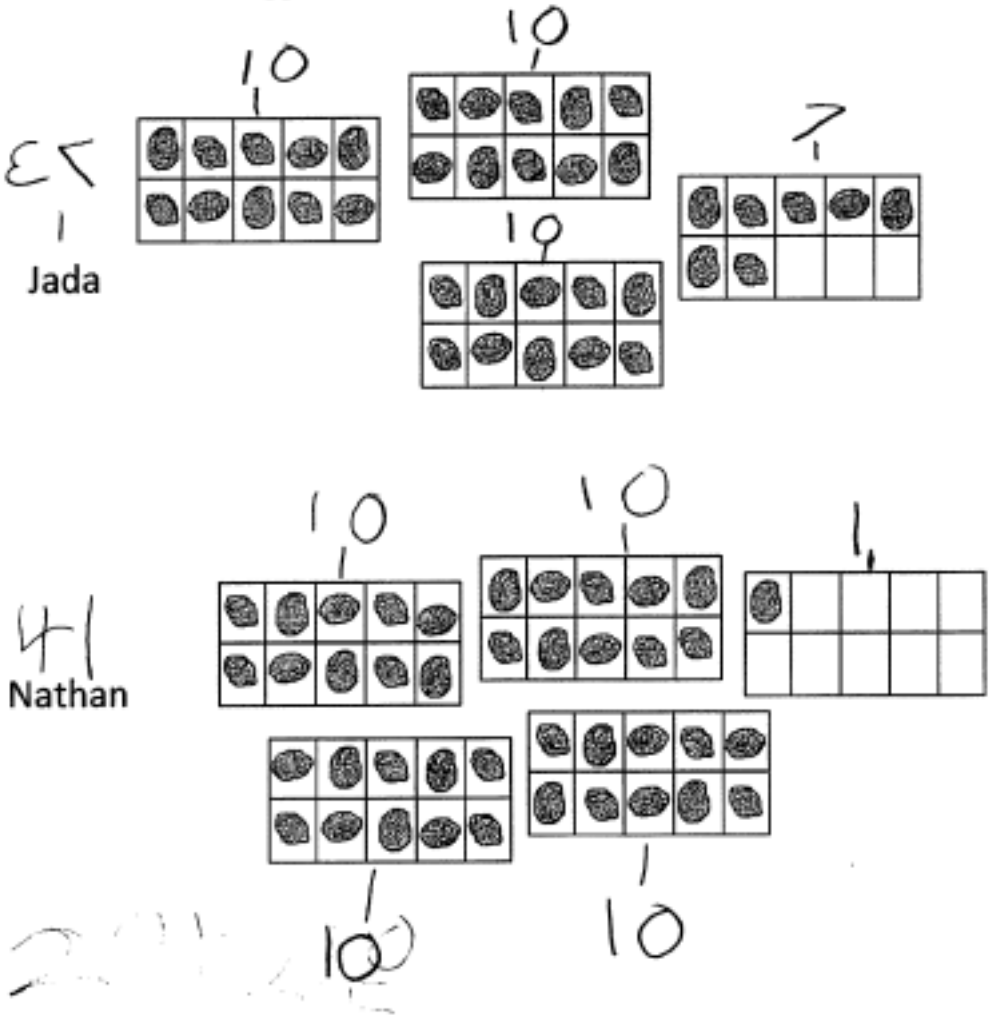

Jada and Nathan both have rock collections.

Who has the bigger collection? Show how you know.

K

@2016 OGAPMath LLC. For noncommercial use only. This product is the result of a collaborative effort between the Ongoing Assessment Project (OGAP) and the Consortium for Policy Research in Education (CPRE) which was funded by the National Science Foundation (DRL-16208888).

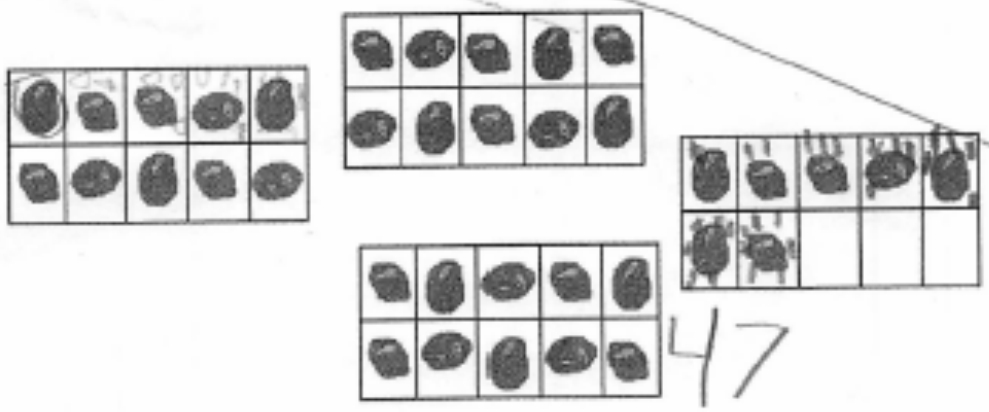

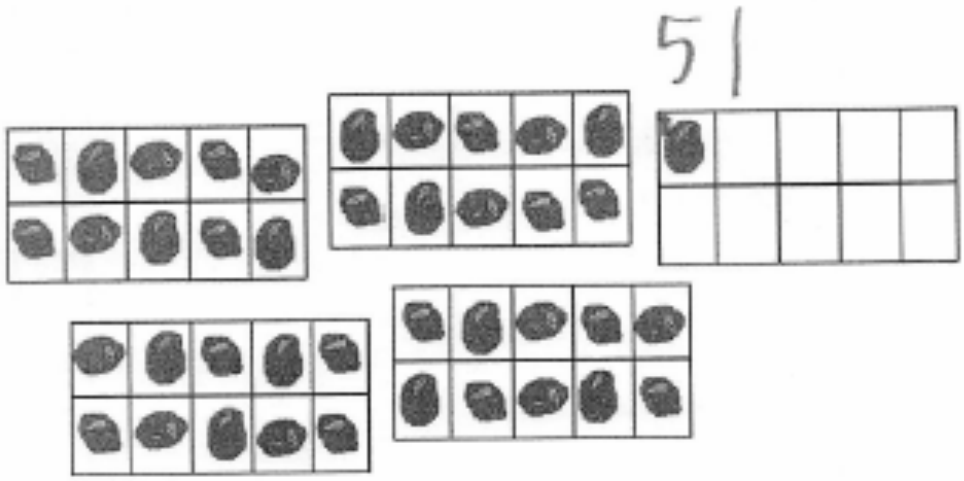

Jada and Nathan both have rock collections.

Who has the bigger collection? Show how you know.

L

@2016 OGAPMath LLC. For noncommercial use only. This product is the result of a collaborative effort between the Ongoing Assessment Project (OGAP) and the Consortium for Policy Research in Education (CPRE) which was funded by the National Science Foundation (DRL-16208888).